Oblicz równanie.

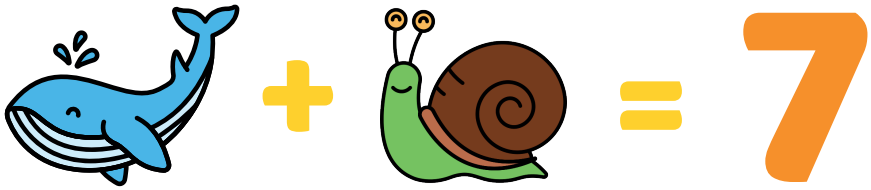

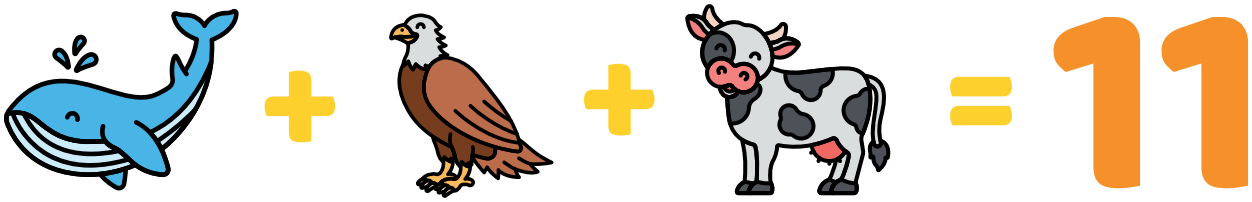

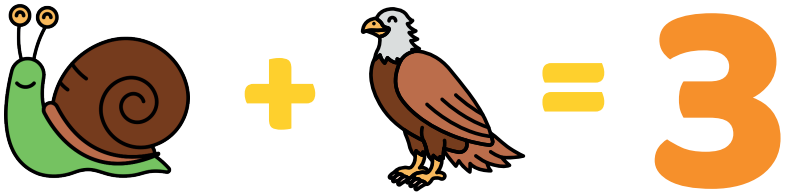

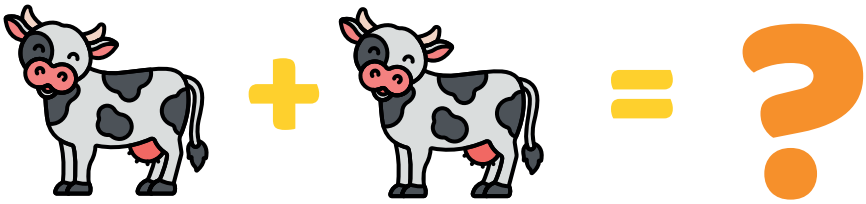

Jakie liczby ukryły się pod postaciami zwierząt?