miasto DZIECI.pl

Jakie liczby ukryły się pod postaciami zwierząt?

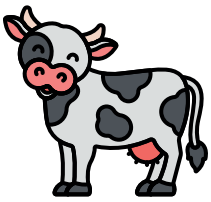 + 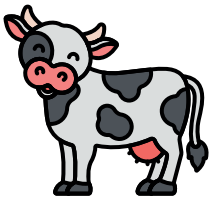 = 10

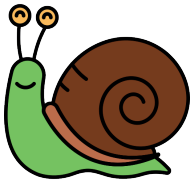 + 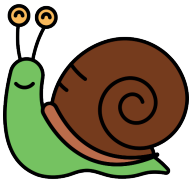 + 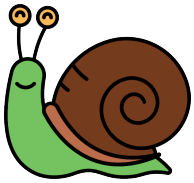 = 6

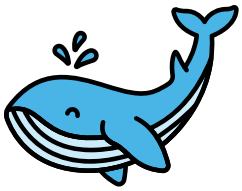 + 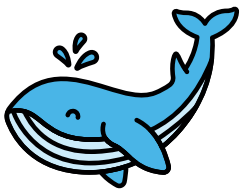 = 18

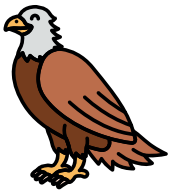 + 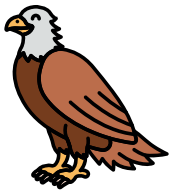 + 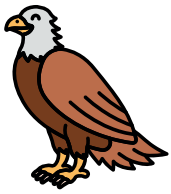 + 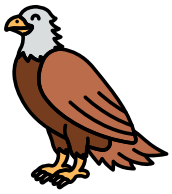 = 12